Name _____

By writing or printing my name in the space above, I hereby affirm that I have neither given nor received assistance in preparing solutions for this exam.

EE 2240

Exam #2

Due by 8:00AM, Tuesday, November 9, 2021

[open book, open notes, calculator and computer allowed – no internet access]

Work must be neat, orderly, and complete in order to receive partial credit.

LTspice solutions are not allowed.

***PLEASE* submit your solutions as a single PDF file.**

1.

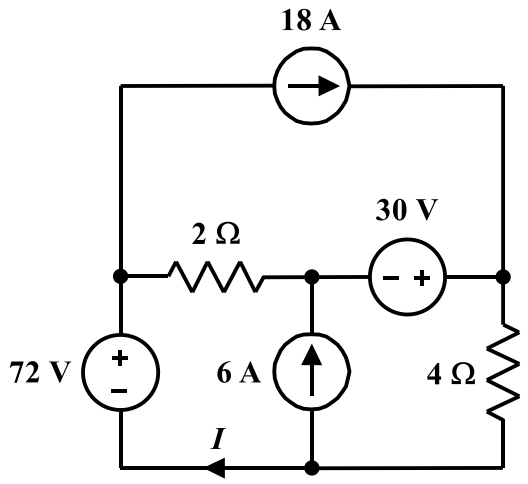

Determine the numerical value of the current *I*.

2.

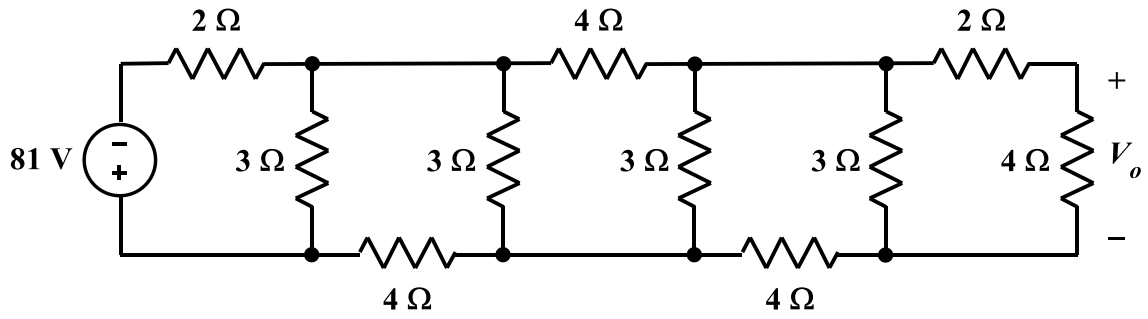

Determine the numerical value of the voltage V_o.

3.

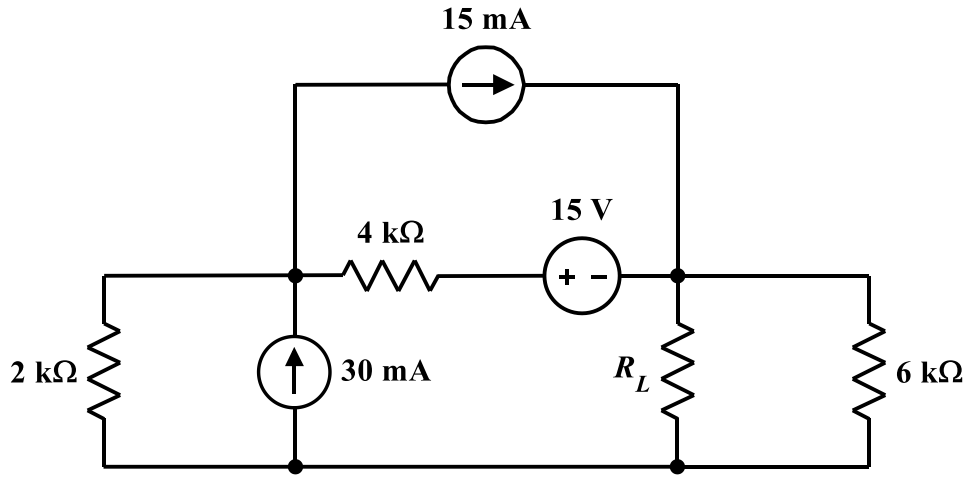

Determine the value of R_L that will absorb maximum power from the remainder of the circuit.

4.

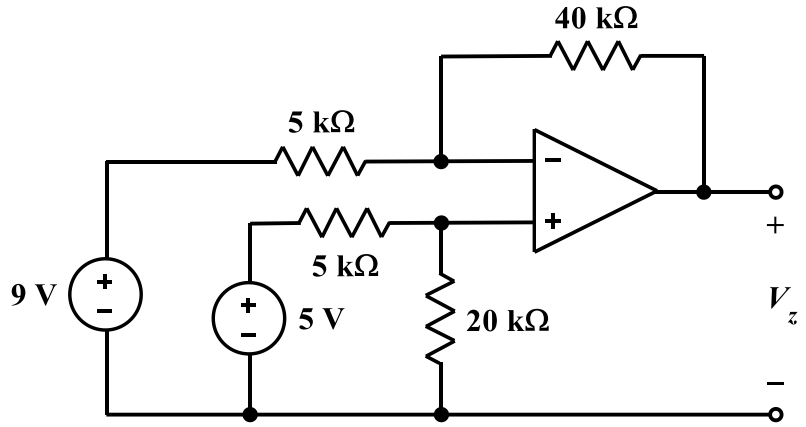

Determine the numerical value of the voltage V_z.